Index No:.....

UNIVERSITY OF RUHUNA – FACULTY OF ALLIED HEALTH SCIENCES

DEPARTMENT OF PHARMACY

FOURTH BPHARM PART I EXAMINATION – APRIL 2023

PH4112 ADVANCED MEDICINAL CHEMISTRY I – SEQ PAPER

TIME: TWO HOURS

INSTRUCTIONS

- There are four questions in **Part A and B** in this paper.
- Answer all questions.
- No paper should be removed from the examination hall.
- Do not use any correction fluid.
- Use illustrations where necessary.

PART A

01.

1.

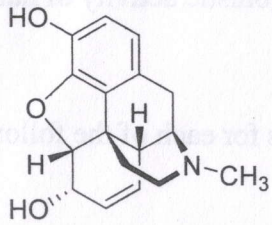

1 The structure of morphine is given below. Illustrate the chemical structures of codeine and diamorphine. ***(10 marks)***

1.2 State two endogenous peptide neurotransmitters that produce morphine-like effects. ***(10 marks)***

1.3 Identify the missing reagents and intermediates in the following synthetic schemes. ***(30 marks)***

1.3.1

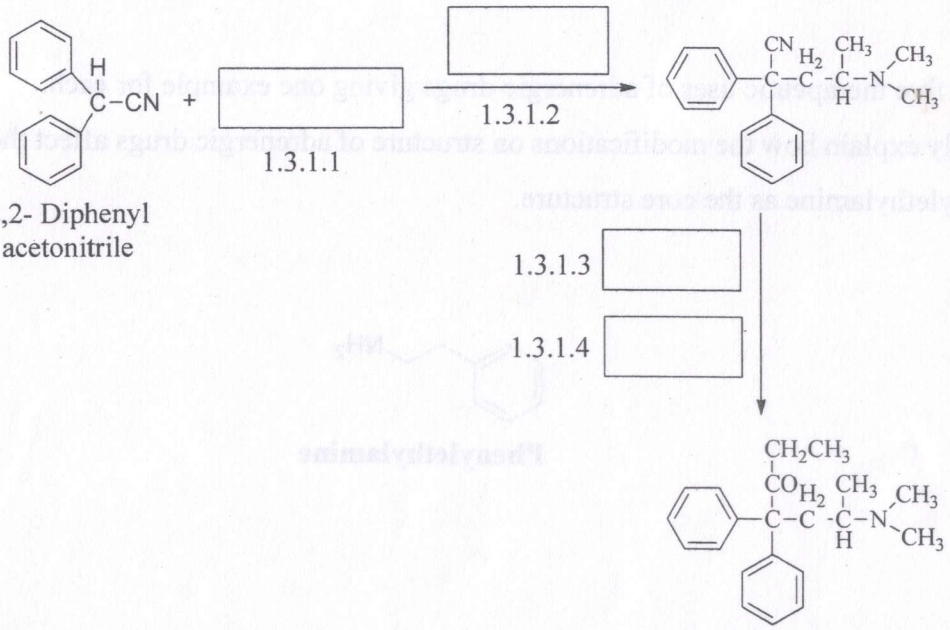

1.3.2

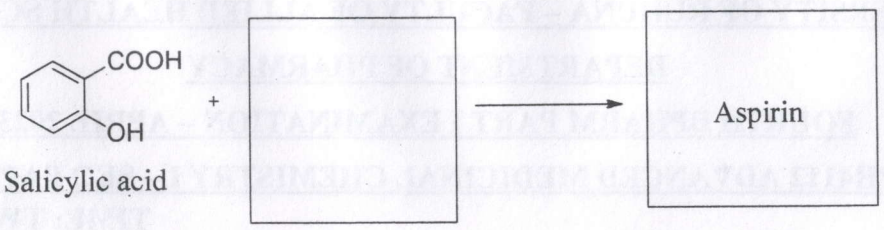

1.

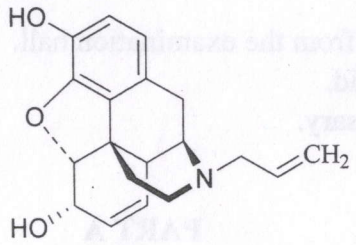

4 The structure of nalorphine is given below.

1.4.1 Compare the structure of morphine with nalorphine. (*10 marks*)

1.4.2 Briefly explain the antagonistic activity of nalorphine using SAR of morphine. (*10 marks*)

1.5 List two inorganic compounds for each of the following gastrointestinal agents. (*30 marks*)

1.5.1 Acidifying agents

1.5.2 Antacids

1.5.3 Saline cathartics

02.

2.1 State five therapeutic uses of adrenergic drugs giving one example for each. (*20 marks*)

2.

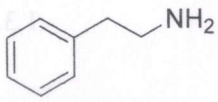

2 Briefly explain how the modifications on structure of adrenergic drugs affect the activity using phenylethylamine as the core structure. (*30 marks*)

Phenylethylamine

2.

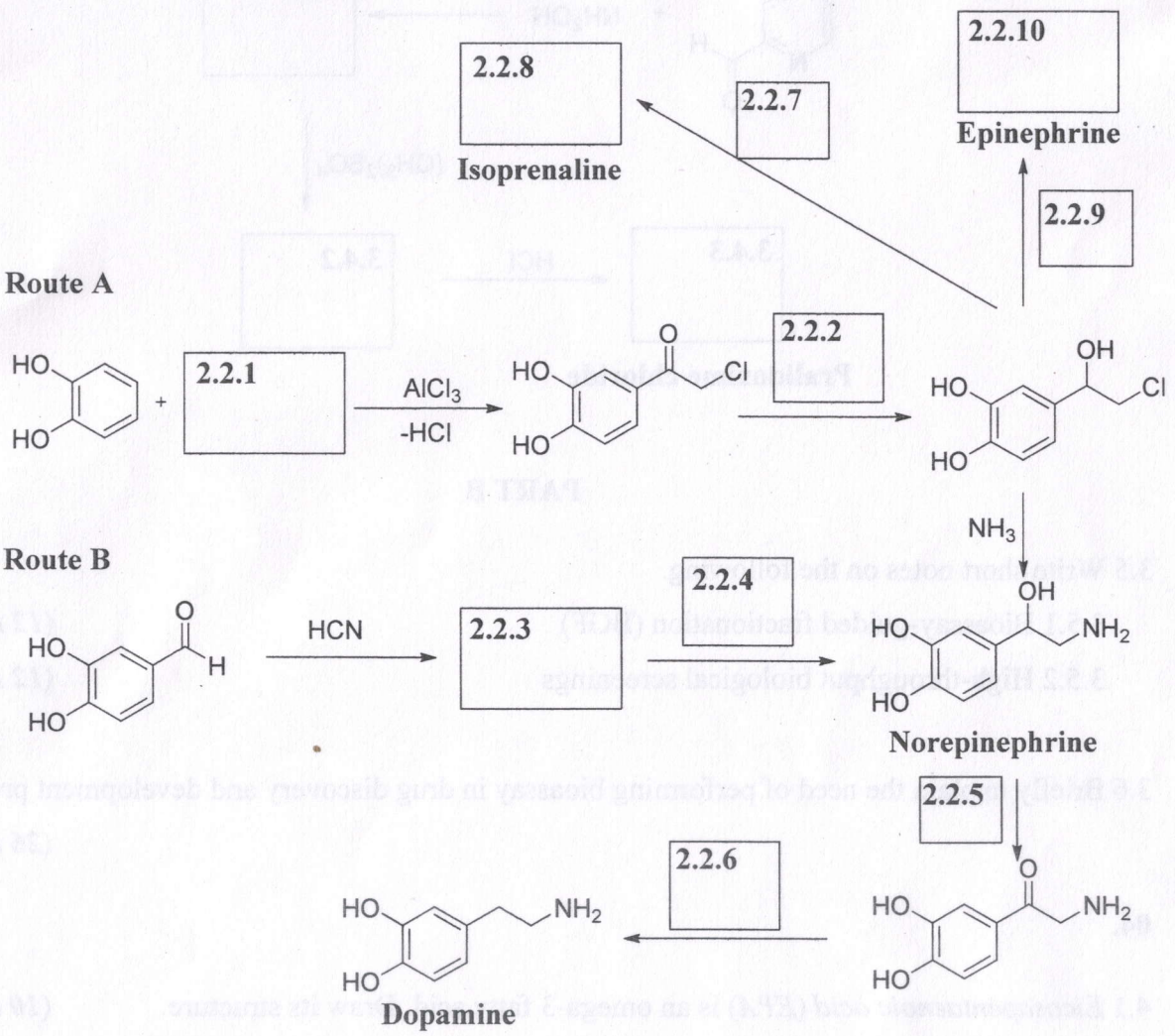

3 A Synthesis plan for several catecholamines is given below. Fill in the missing reagents and products. (*50 marks*)

03.

3.1 List three therapeutic uses of prostaglandins. (*06 marks*)

3.2 Both prostaglandins and leukotrienes are biosynthesized from arachidonic acid. What are the two major enzymes involved in these two pathways? (*04 marks*)

3.3 Briefly explain the modes of action of pralidoxime and atropine in organophosphate poisoning. (*16 marks*)

3.

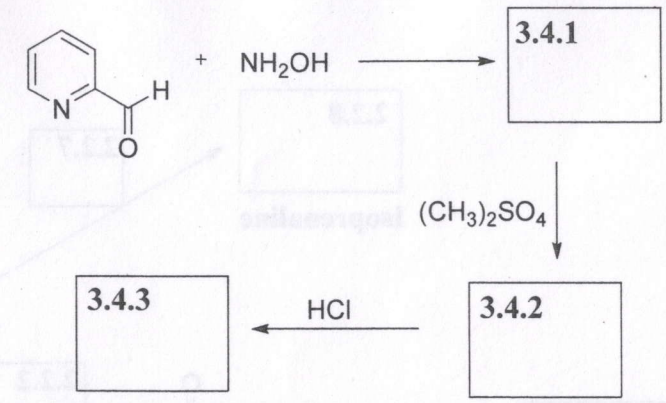

4 Complete the following synthetic pathway of pralidoxime. (*24 marks*)

Pralidoxime chloride

PART B

3.5 Write short notes on the following.

3.5.1 Bioassay-guided fractionation (BGF) (*12 marks*)

3.5.2 High-throughput biological screenings (*12 marks*)

3.6 Briefly explain the need of performing bioassay in drug discovery and development process. (*26 marks*)

04.

4.1 *Eicosapentaenoic acid* (*EPA*) is an omega-3 fatty acid. Draw its structure. (*10 marks*)

4.

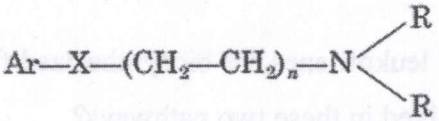

2 The essential pharmacophore for histamine H_1 antagonistic activity is given below. Briefly explain four-important structural features required for the optimum antihistaminic activity. (*20 marks*)